cuemath
THE MATH EXPERT

Get better at Math. Get better at everything.

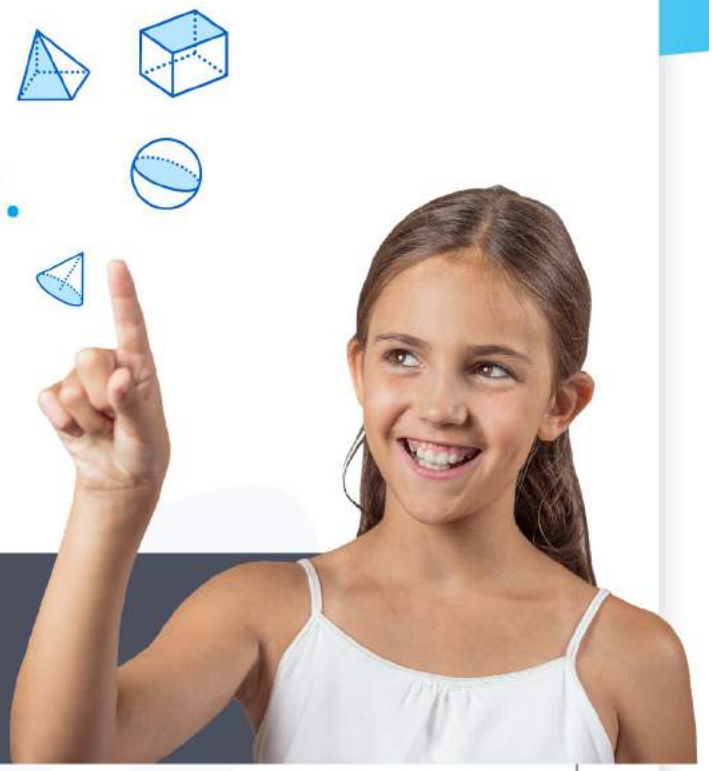

Come experience the Cuemath methodology and ensure your child stays ahead at math this summer.

Adaptive Platform | **Interactive Visual Simulations** | **Personalized Attention**

For Grades 1 - 10

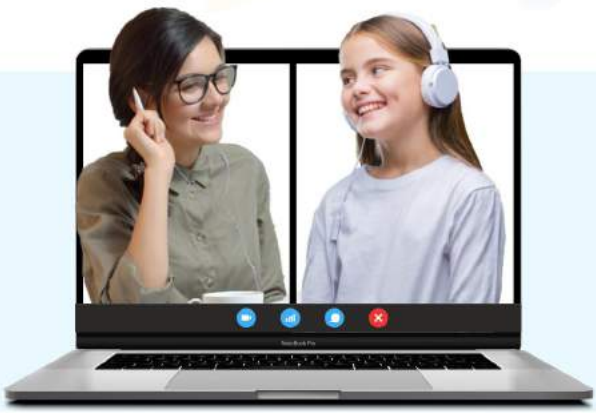

LIVE online classes by trained and certified experts.

Get the Cuemath advantage

Book a FREE trial class

READING A METRIC RULER WORKSHEET, I

1)

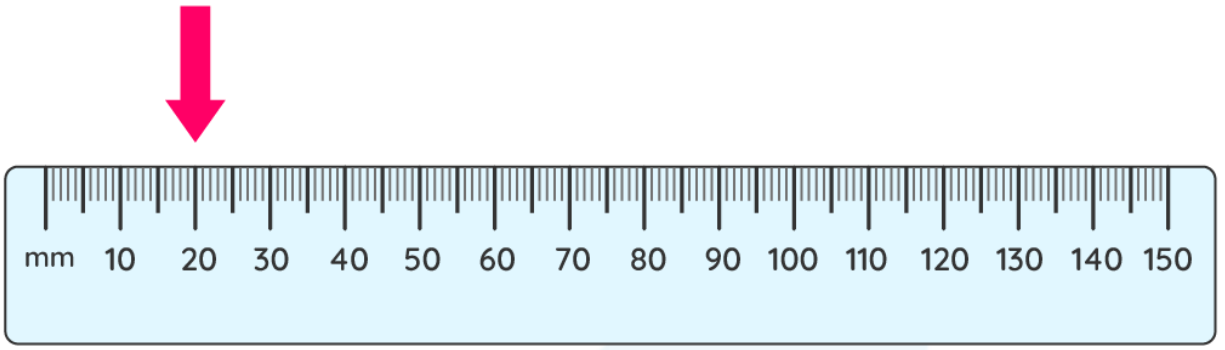

What is the measurement that is shown by the arrow on the ruler?

2)

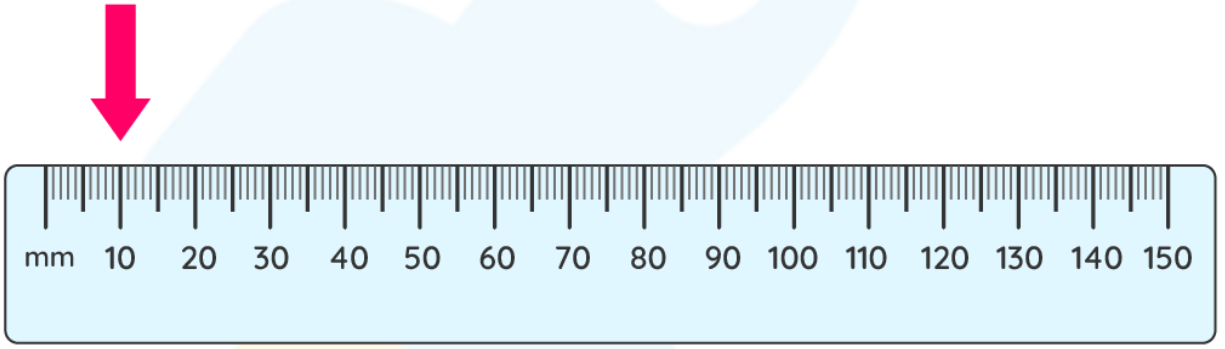

Examine and write the measurement shown by the ruler:

3)

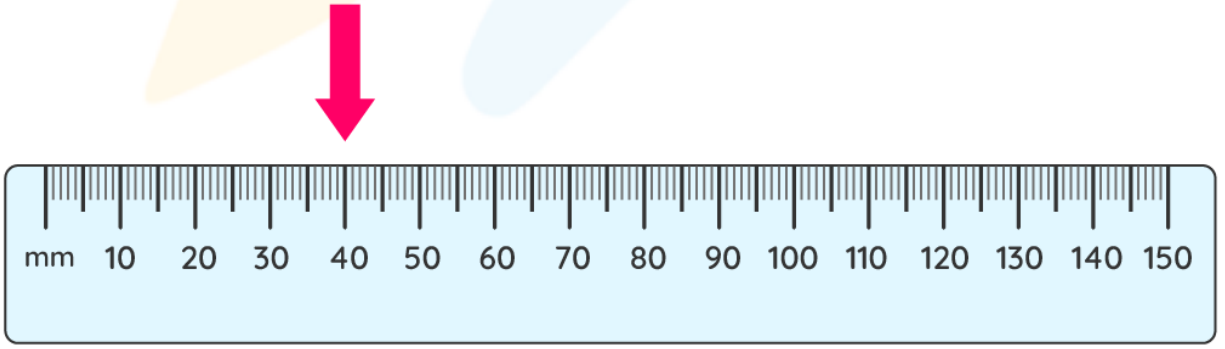

What is the measurement shown by the ruler?

4)

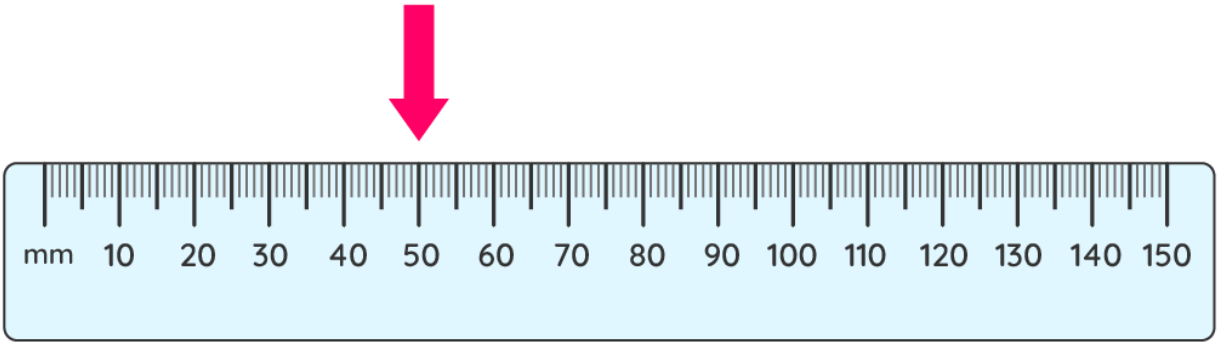

Frida was given a task to read the ruler. If she was asked to note the reading shown by the pointer on the ruler. What is the reading?

5)

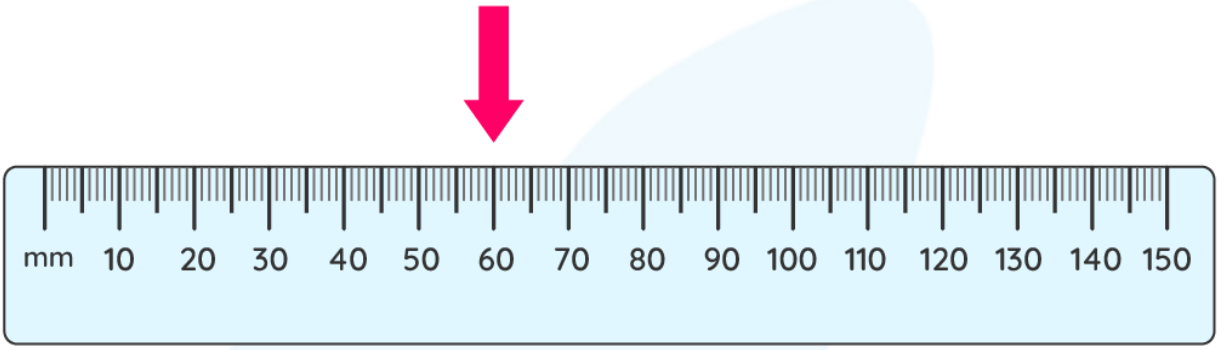

Write the pointed mark in cm.

6)

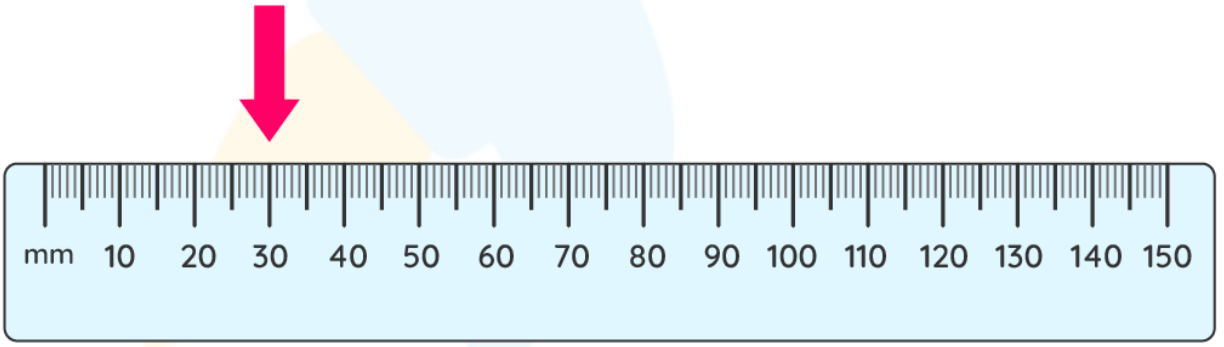

Write the number shown by the arrow on the ruler.

7)

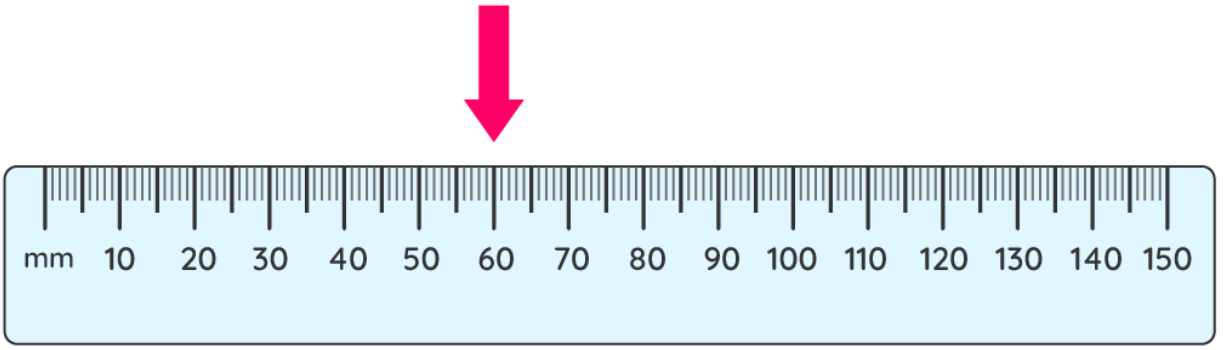

Write the given mark in.

8)

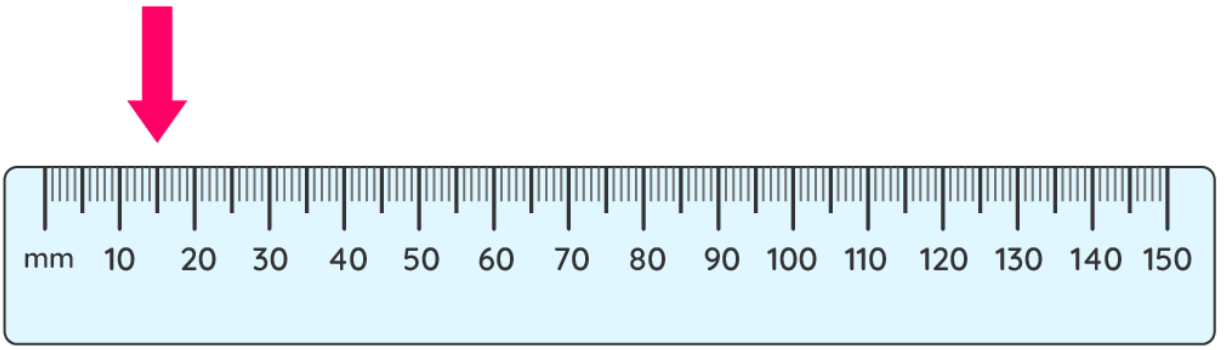

Write the measurement shown by the ruler which is pointed by the arrow.

9)

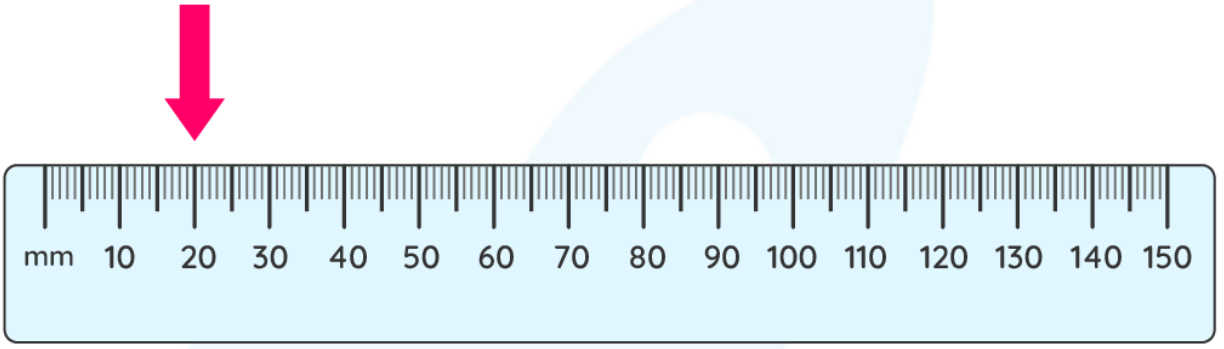

Mark 20 mm on the ruler.
Answer:

10)

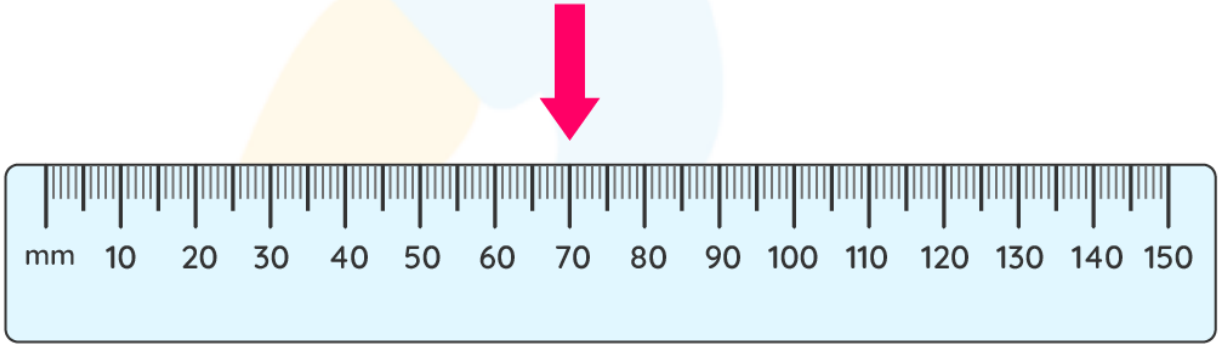

What is the measurement shown by the arrow on the ruler?

cuemath
THE MATH EXPERT

When you learn math in an interesting way, you never forget.

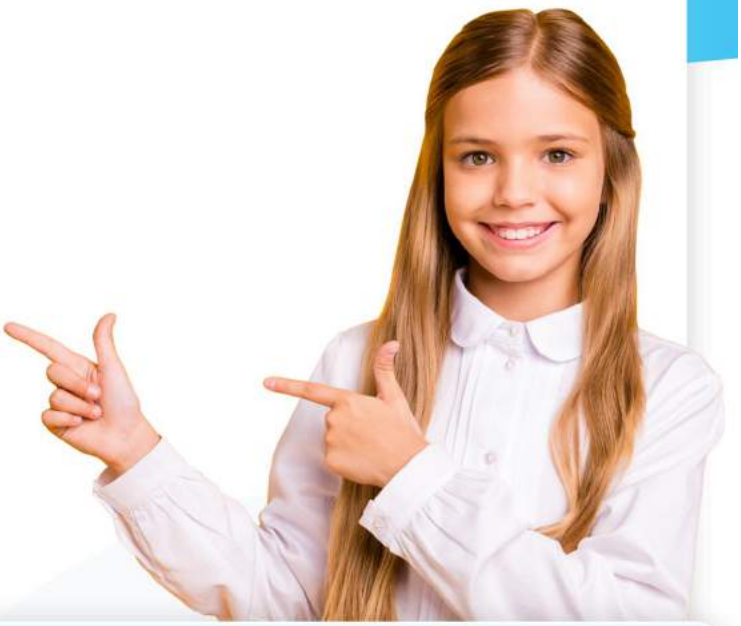

25 Million
Math classes & counting

100K+
Students learning Math the right way

20+ Countries
Present across USA, UK, Singapore, India, UAE & more.

Why choose Cuemath?

"Cuemath is a valuable addition to our family. We love solving puzzle cards. My daughter is now visualizing maths and solving problems effectively!"

- Gary Schwartz

"Cuemath is great because my son has a one-on-one interaction with the teacher. The instructor has developed his confidence and I can see progress in his work. One-on-one interaction is perfect and a great bonus."

- Kirk Riley

"I appreciate the effort that miss Nitya puts in to help my daughter understand the best methods and to explain why she got a problem incorrect. She is extremely patient and generous with Miranda."

- Barbara Cabrera

Get the Cuemath advantage

Book a FREE trial class

ANSWERS

1)	20 mm
2)	10 mm
3)	40 mm
4)	50 mm
5)	6 cm
6)	30 mm
7)	2.36 in
8)	15 mm
9)	
10)	70 mm