cuemath
THE MATH EXPERT

Get better at Math. Get better at everything.

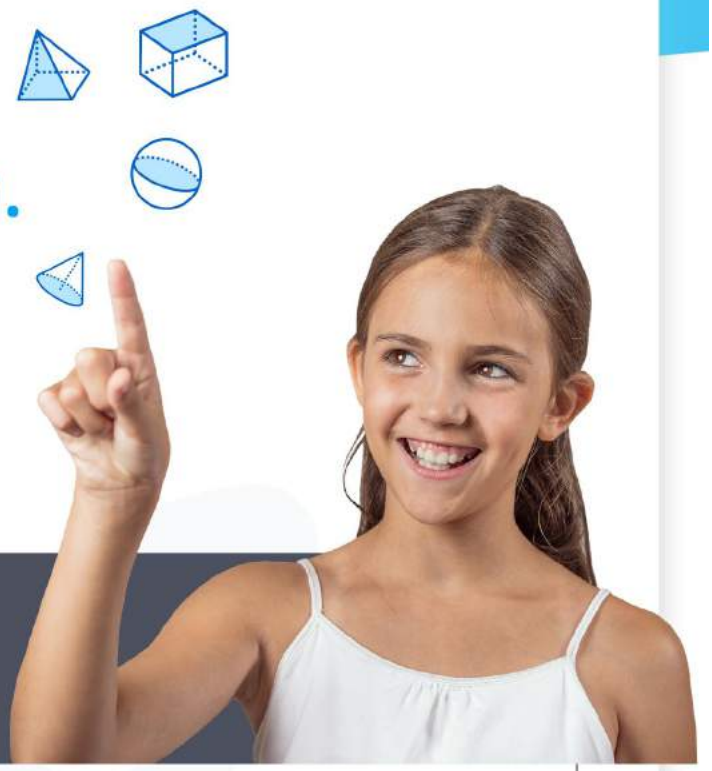

Come experience the Cuemath methodology and ensure your child stays ahead at math this summer.

Adaptive Platform | **Interactive Visual Simulations** | **Personalized Attention**

For Grades 1 - 10

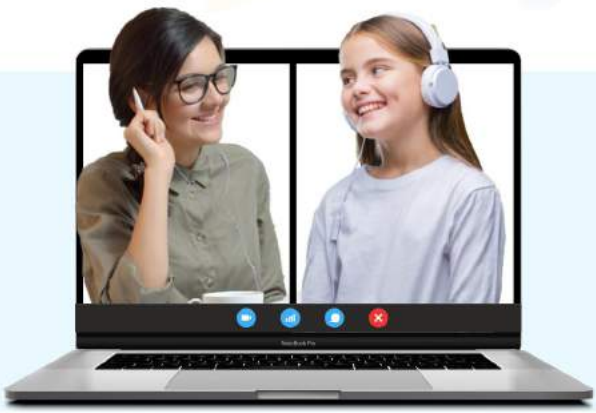

LIVE online classes by trained and certified experts.

Get the Cuemath advantage

Book a FREE trial class

Kindergarten Graphing Worksheet

Q.1.

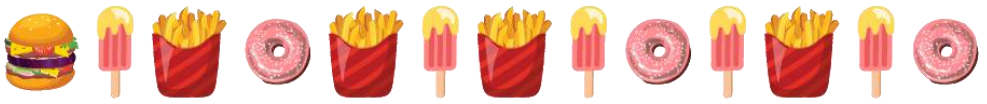

Count the food items and color the graph.

	1	2	3	4	5
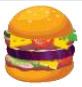					
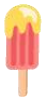					
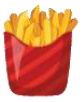					
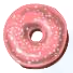					

Q.2.

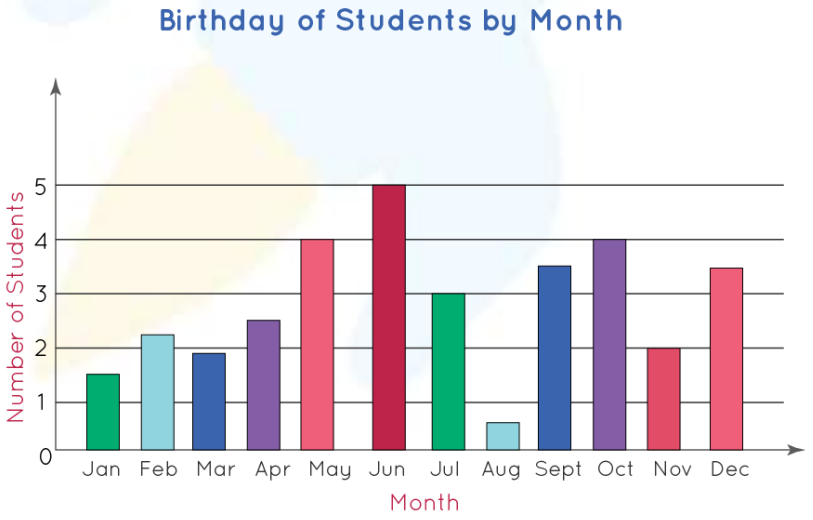

In which month 5 students have their birthdays?

a. June
b. September

Q.3.

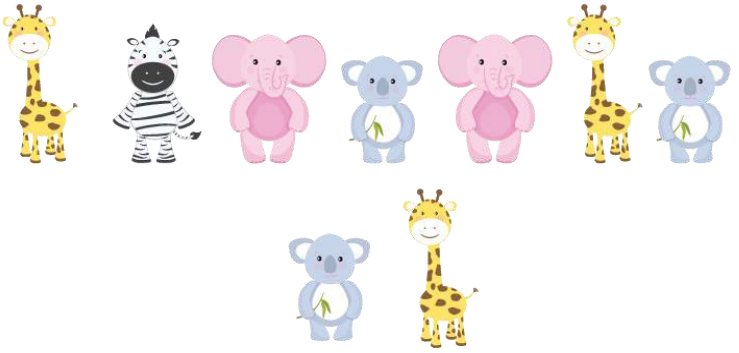

Count the animals and color the graph.

	1	2	3	4	5
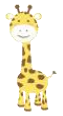					
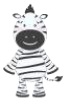					
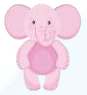					
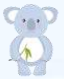					

Q.4.

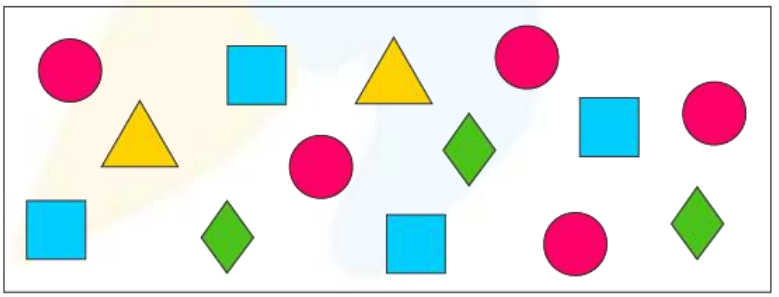

Count the shapes and color the graph.

	1	2	3	4	5
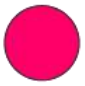					
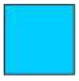					
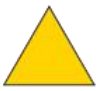					
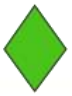					

Q.5.

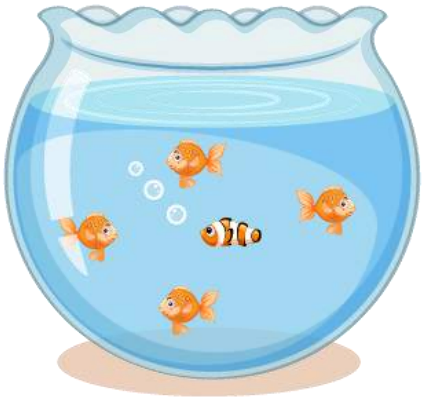

Count the fish in the fish bowl and color the graph.

	1	2	3	4	5
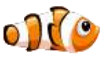					
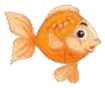					

Q.6.

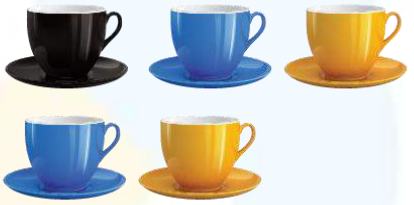

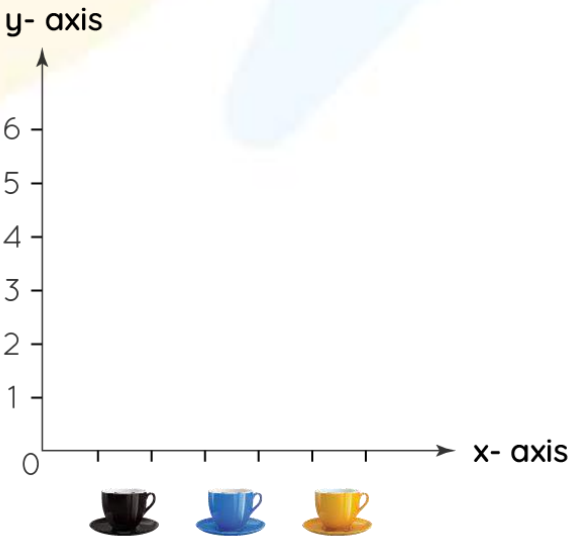

Draw the graph for the cups.

Q.7.

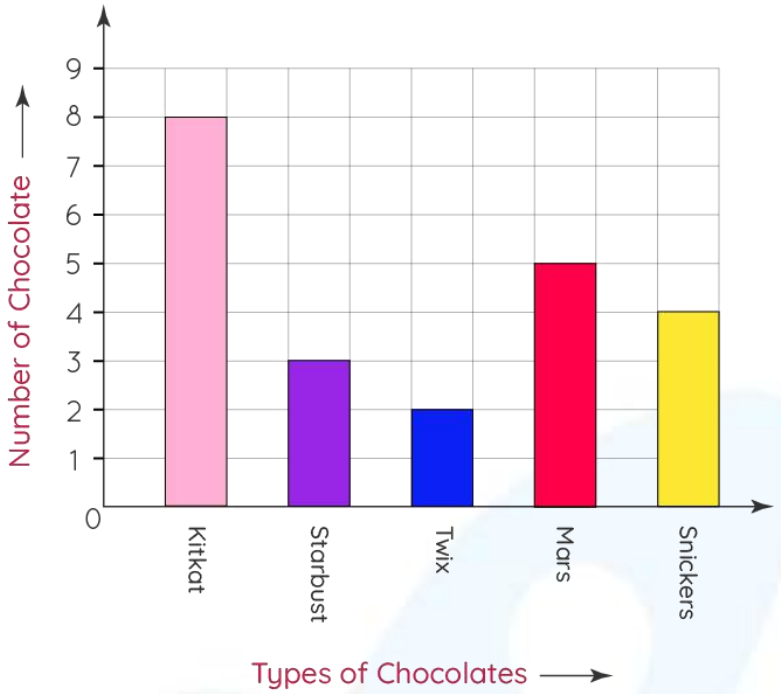

Study the graph and answer.

____ chocolate is 2 in number.

a. Twix
b. Mars

Q.8.

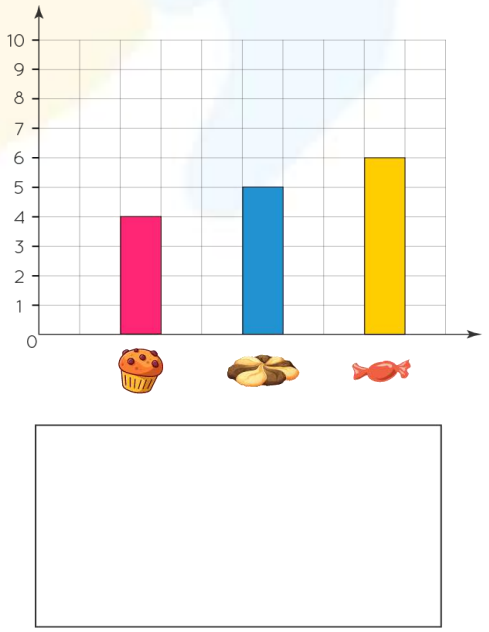

Draw the correct number of objects in the box.

Q.9.

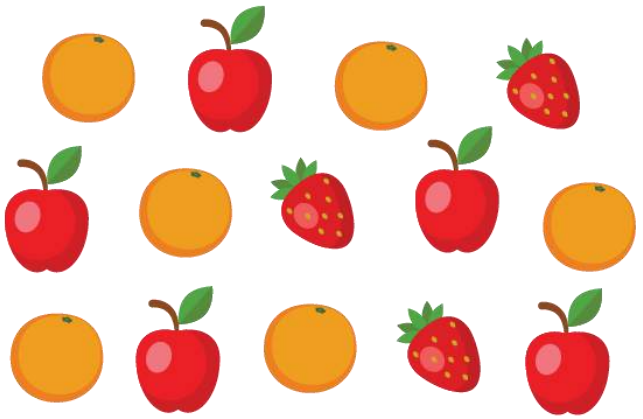

Count the fruits and draw the fruit on the table.

	1	2	3	4	5	6
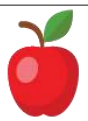						
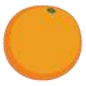						
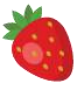						

Q.10.

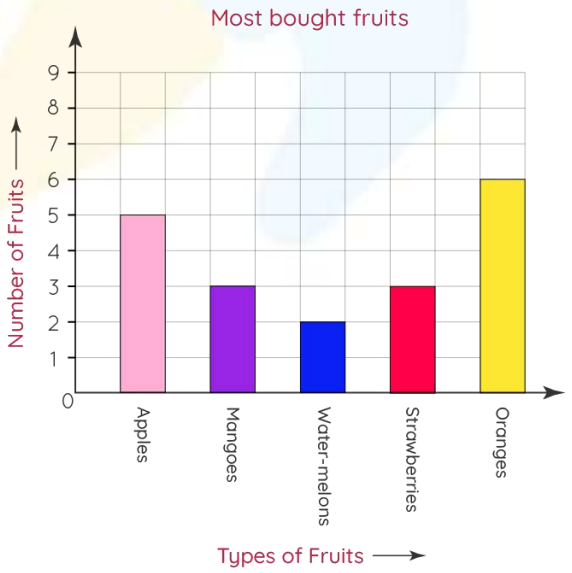

Study the graph and tick the correct answer.

a. The most bought fruit is oranges.

b. The least bought fruit is mangoes.

cuemath
THE MATH EXPERT

When you learn math in an interesting way, you never forget.

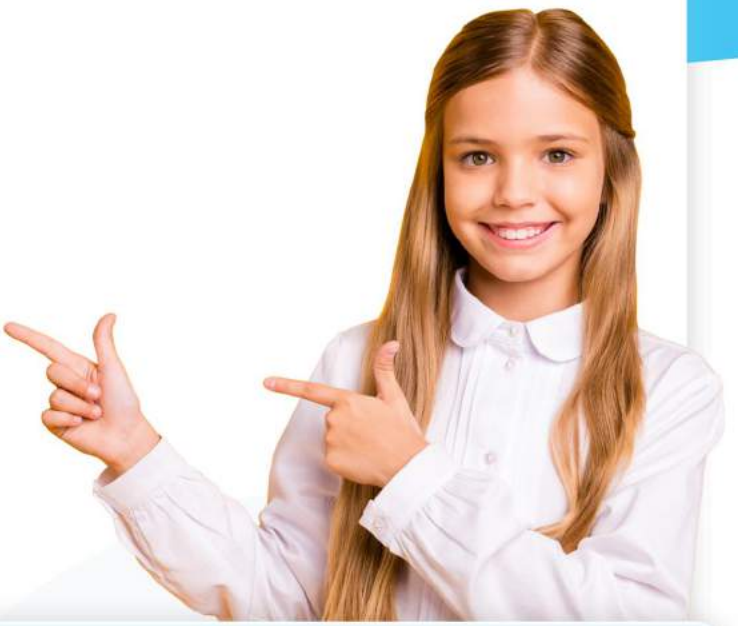

25 Million
Math classes & counting

100K+
Students learning Math the right way

20+ Countries
Present across USA, UK, Singapore, India, UAE & more.

Why choose Cuemath?

"Cuemath is a valuable addition to our family. We love solving puzzle cards. My daughter is now visualizing maths and solving problems effectively!"

- Gary Schwartz

"Cuemath is great because my son has a one-on-one interaction with the teacher. The instructor has developed his confidence and I can see progress in his work. One-on-one interaction is perfect and a great bonus."

- Kirk Riley

"I appreciate the effort that miss Nitya puts in to help my daughter understand the best methods and to explain why she got a problem incorrect. She is extremely patient and generous with Miranda."

- Barbara Cabrera

Get the Cuemath advantage

Book a FREE trial class

ANSWERS

1)

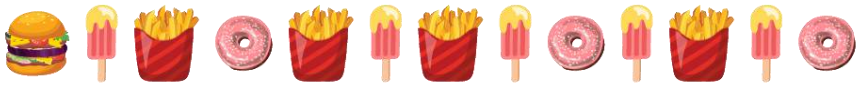

	1	2	3	4	5

2) a.

3)

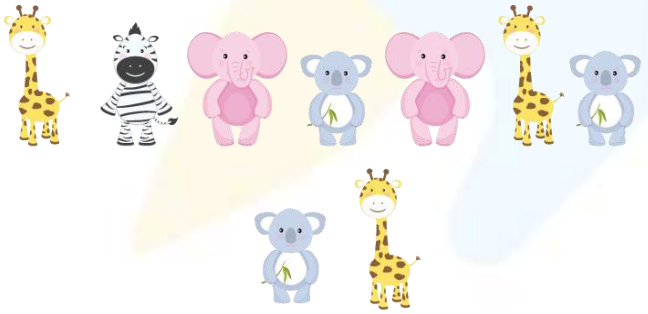

	1	2	3	4	5

4)

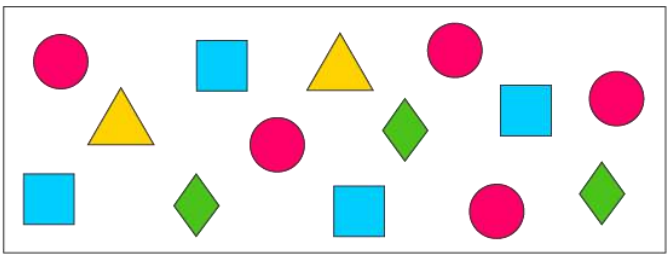

	1	2	3	4	5

5)

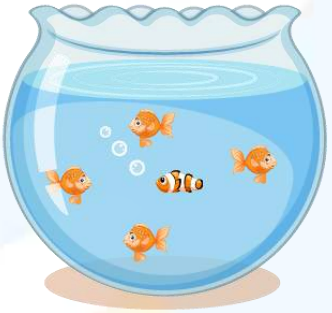

	1	2	3	4	5

6)

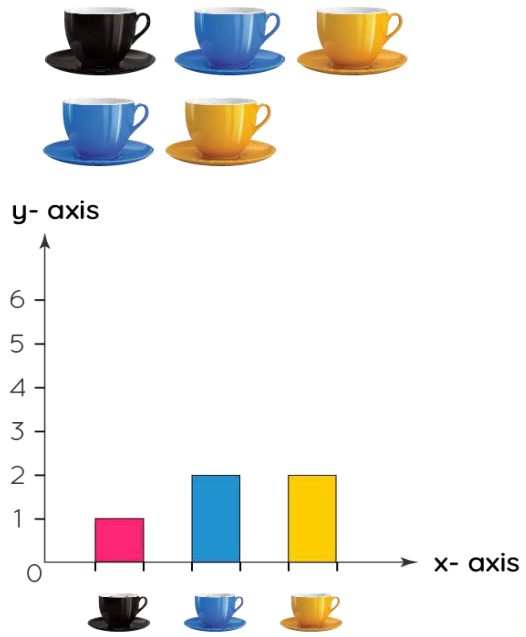

7) a.

8)

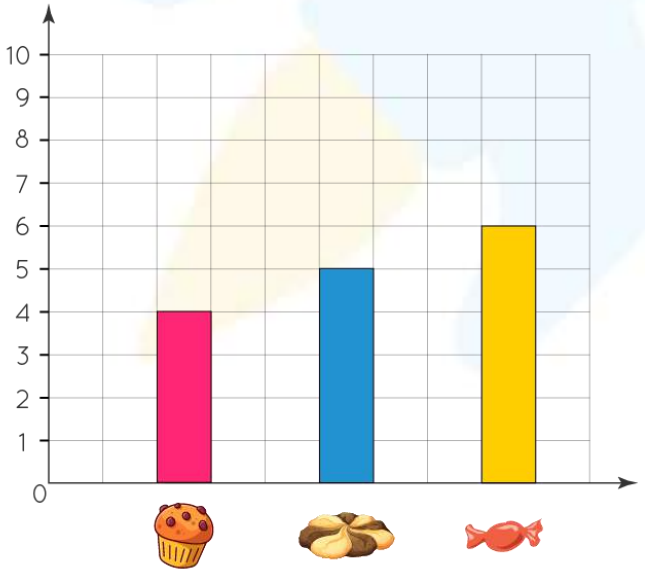

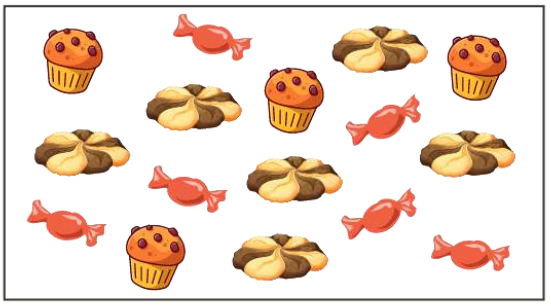

9)

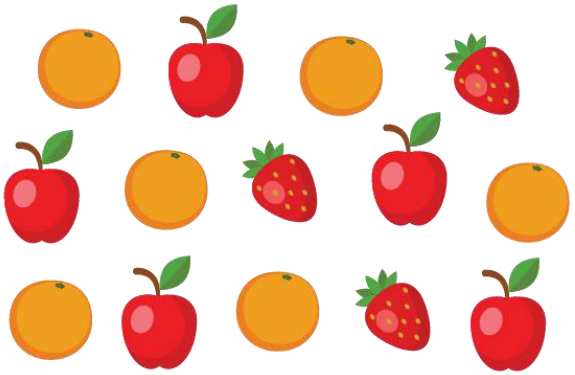

	1	2	3	4	5	6

10) a.

FUN FACT

1.

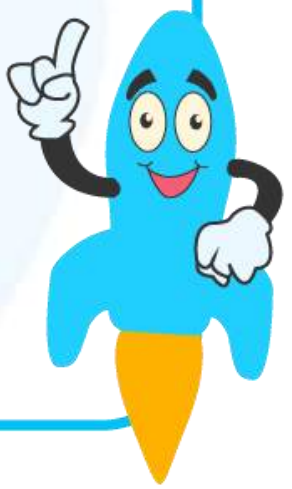

Bar graphs are one of the examples of data handling.

2. Bar graphs are an excellent tool when representing data that are independent of one another and don't need to be in any specific order while being represented.

3. The bars provide a visual display for comparing quantities in different categories.